Tall or Short?

Look at the pictures and answer the questions.

Name _____

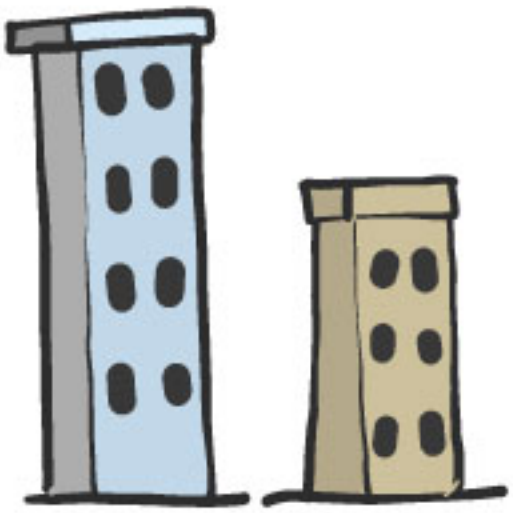

Which building is taller? Circle it.

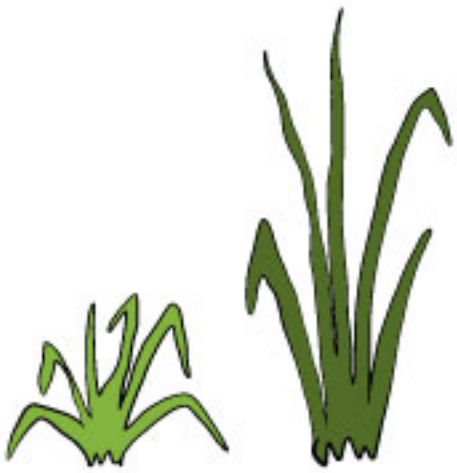

Which grass is shorter? Circle it.

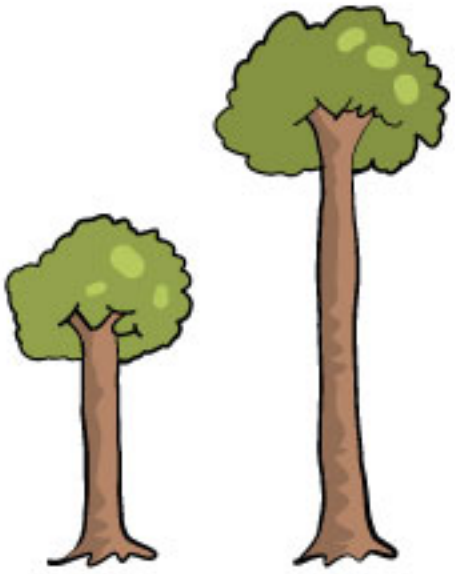

Which tree is taller? Circle it.

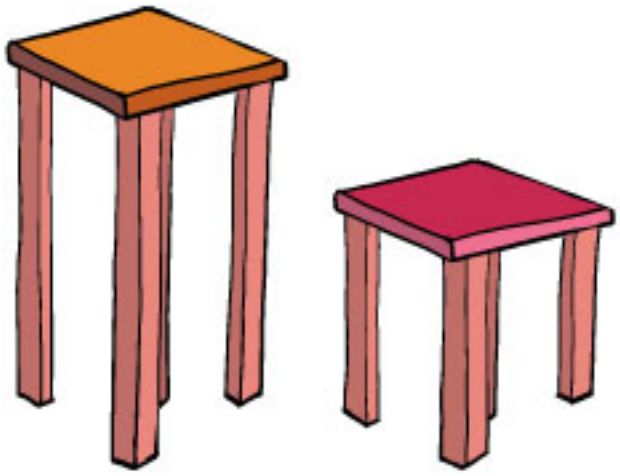

Which table is shorter? Circle it.

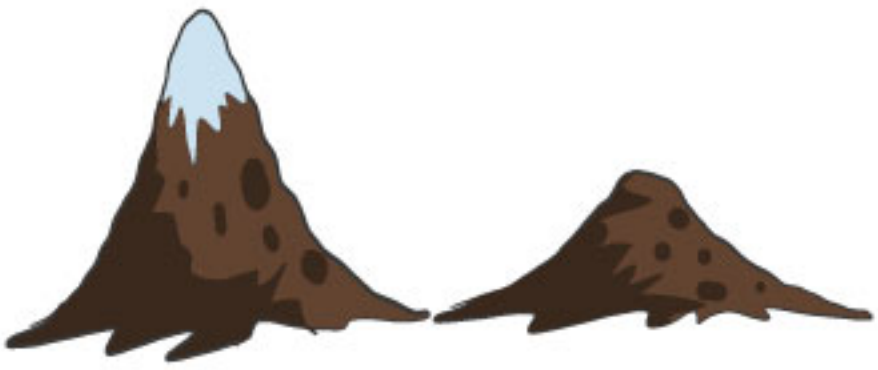

Which mountain is taller? Circle it.

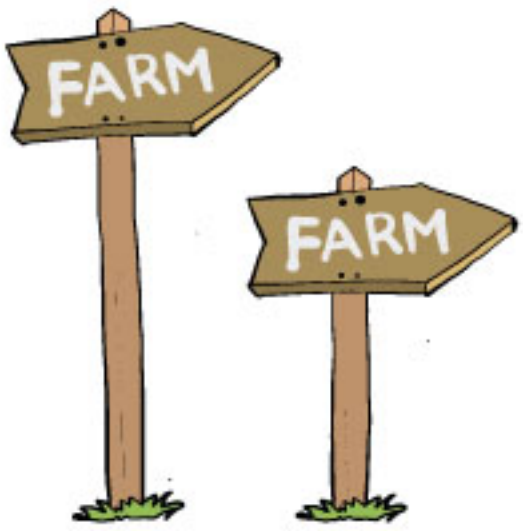

Which post is shorter? Circle it.